DOSPDP

BY COLONEL VYAS

DEFENCE ORIENTED SSB AND PERSONALITY DEVELOPMENT PROGRAM

ANSWER SHEET

Name _____ Date _____ Time limit 30 min / 40 Questions

INSTRUCTIONS

1. Use blue/black ball point pen only.
2. Use of pencil on the OMR answer sheet is prohibitated
3. Do not mark anything on the OMR sheet.
4. Do not fold the OMR Sheet.
5. Make sure that you put your signature and date below the answer sheet IN THE PROVIDED BOX ONLY.
6. Darken the circle properly leaving no space. Don't put a tick mark or a cross mark where it is specified that you fill the bubbles completely. Half-filled or over-filled bubbles will not be read by the software.

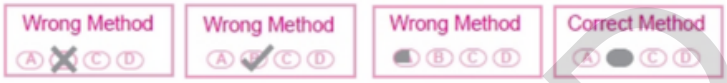

A B C D E F G H I J K L M N O P Q R S T U V W X Y Z

1. (a) (b) (c) (d)	11. (a) (b) (c) (d) (e)	21. (a) (b) (c) (d) (e)	31. (a) (b) (c) (d)
2. (a) (b) (c) (d)	12. (a) (b) (c) (d) (e)	22. (a) (b) (c) (d) (e)	32. (a) (b) (c) (d)
3. (a) (b) (c) (d)	13. (a) (b) (c) (d) (e)	23. (a) (b) (c) (d) (e)	33. (a) (b) (c) (d)
4. (a) (b) (c) (d) (e)	14. (a) (b) (c) (d)	24. (a) (b) (c) (d) (e)	34. (a) (b) (c) (d) (e)
5. (a) (b) (c) (d) (e)	15. (a) (b) (c) (d)	25. (a) (b) (c) (d) (e)	35. (a) (b) (c) (d)
6. (a) (b) (c) (d) (e)	16. (a) (b) (c) (d) (e)	26. (a) (b) (c) (d) (e)	36. (a) (b) (c) (d)
7. (a) (b) (c) (d)	17. (a) (b) (c) (d) (e)	27. (a) (b) (c) (d) (e)	37. (a) (b) (c) (d)
8. (a) (b) (c) (d) (e)	18. (a) (b) (c) (d)	28. (a) (b) (c) (d) (e)	38. (a) (b) (c) (d)
9. (a) (b) (c) (d)	19. (a) (b) (c) (d)	29. (a) (b) (c)	39. (a) (b) (c) (d)
10. (a) (b) (c) (d) (e)	20. (a) (b) (c) (d) (e)	30. (a) (b) (c) (d)	40. (a) (b) (c) (d) (e)

Candidate Sign.

DOSPDP BY COL PP VYAS

OIR MOCK - 1

colonelvyas.org

DOSPDP

BY COLONEL VYAS

DEFENCE ORIENTED SSB AND PERSONALITY DEVELOPMENT PROGRAM

Name _____ Date _____ Time limit 30 min / 40 Questions

1. **Find the next figure -**

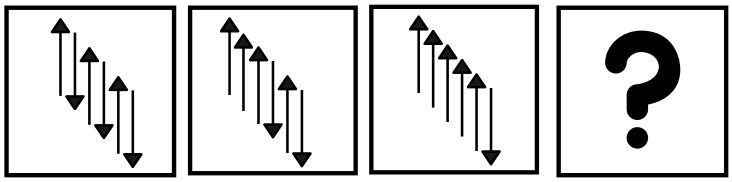

Options:

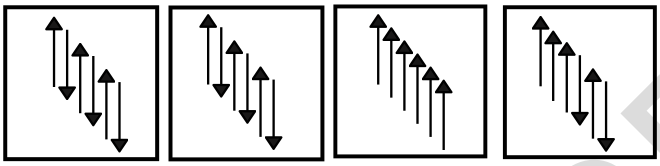

a b c d

2. **Write the last letter of the rearranged sentence-**

not that gold glitters is all

Options: a. T b. S c. D d. L

3. **If 'white' is called 'blue', 'blue' is called 'red', 'red' is called 'yellow', 'yellow' is called 'green', 'green' is called 'black' is called 'violet' and 'violate' is called 'orange', then what would be the 2nd letter of colour of human blood.**

Options: a. L b. E c. I d. R

4. **_____ : trail :: grain : grail**

Options: a. grail b. grainy c. train d. Trol e. path

5. **(AGE) : (ZHD) :: (ASK) : ____**

Options: a. ZRM b. ZTM c. BTJ d. BTJ e. ZTJ

6.

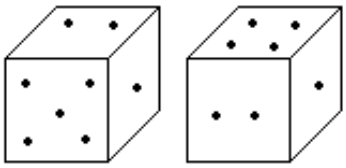

Two positions of dice are shown below. How many points will appear on the opposite to the face containing 5 points?

Options

a. 3
b. 1
c. 2
d. 4
e. 6

DOSPDP BY Col PP Vyas

7.

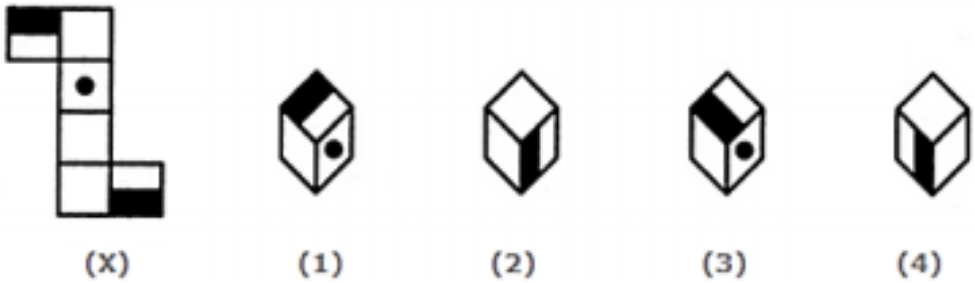

Choose the box that is similar to the box formed from the given sheet of paper (X)?

(a) Only one (b) Only two (c) Only three (d) All of these

8. **Which letter replaces the question mark.**

N	252	R
T	500	Y
Y	400	P
K	132	L
G	182	?

Options
a. M
b. R
c. S
d. W
e. Z

9. **Of the five villages P, Q, R, S and T situated close to each other, P is to the West of Q, R is to the South of P, T is to the North of Q and S is to the East of T. Then, in which direction R is with respect to S?**

Options: (a) North-West (b) South-East (c) North-East (d) South-West (e) North

10. **Choose the number which is different from others in the group?**

Options: (a) 64 (b) 162 (c) 27 (d) 144 (e) 180

11.

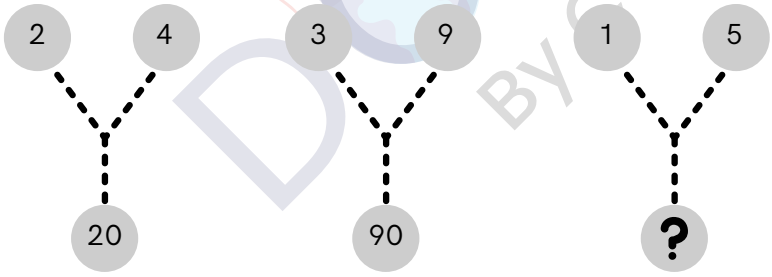

Which number replaces the question mark.

Options
a. 50
b. 10
c. 26
d. 36
e. 70

12. **Rearrange these parts which are labelled P, Q, R and S to produce the correct sentence.**

When he

P : did not know

Q : he was nervous and

R : heard the hue and cry at midnight

S : what to do

The Proper sequence should be:

Options a. RQPS b. QSPR c. SQPR d. PQRS e. QPSR

DOSDPE BY GOPI VYAS

13. **Choose the number pair/group which is different from others?**

Options: (a) 7: 22 (b) 12 : 37 (c) 8 : 33 (d) 15 : 46 (e) 6 : 19

14. **Find the odd one out-**

Options: (a) Crusade (b) Campaign (c) Expedition (d) Cruise

15. **Which of the following diagrams indicates the best relation between Travelers, Train and Bus ?**

A. 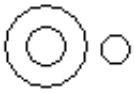 B. 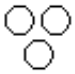 C. 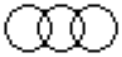 D. 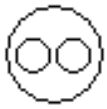

16.

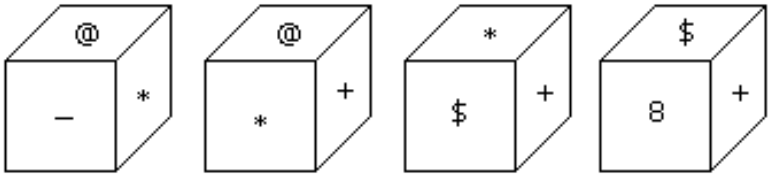

Which symbol will be on the face opposite to the face with symbol * ?

Options a. @
b. $
c. 8
d. +
e. *

17. **The total of the ages of Amar, Akbar and Anthony is 80 years. What was the total of their ages three years ago ?**

Options a. 77 b. 79 c. 89 d. 71 e. 57

18. **Which of the following diagrams indicates the best relation between Author, Lawyer and Singer ?**

Options

A. 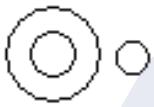 B. 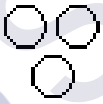 C. 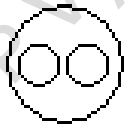 D. 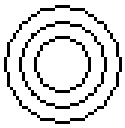

19. **Choose the word which is different from the rest.**

Options A. Kiwi B. Eagle C. Emu D. Ostrich

20.

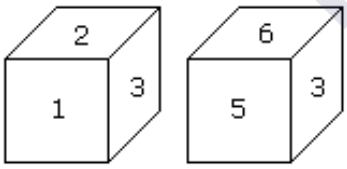

Which digit will appear on the face opposite to the face with number 4?

Options a. 1
b. 2
c. 3
d. 5
e. 6

21. **Find out which of the figures (1), (2), (3) and (4) can be formed from the pieces given in figure (X).**

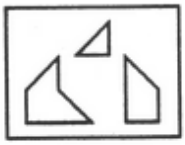
(X)

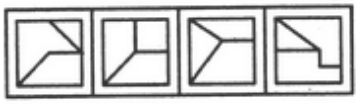
(1) (2) (3) (4)

Options a. 1
b. 2
c. 3
d. 4

DSDPD By Col PP Vyas

22.

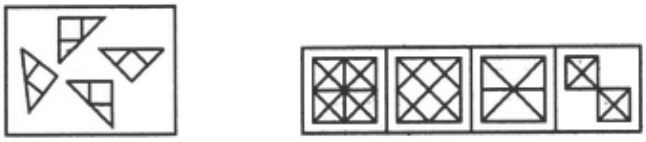

Find out which of the figures (1), (2), (3) and (4) can be formed from the pieces given in figure (X).

Options a. 1
b. 2
c. 3
d. 4

23.

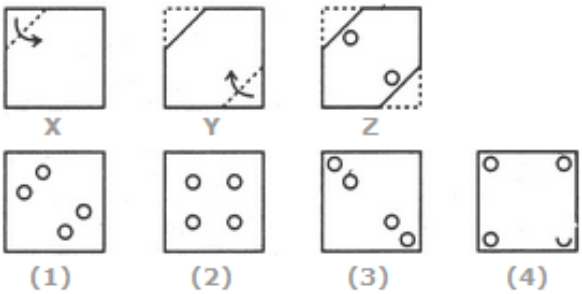

Choose a figure which would most closely resemble the unfolded form of Figure (Z).

Options a. 1
b. 2
c. 3
d. 4

24.

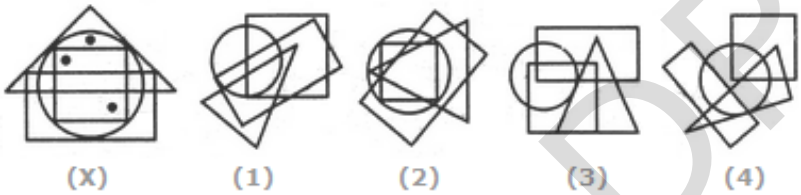

Select the figure which satisfies the same conditions of placement of the dots as in Figure-X.

Options a. 1
b. 2
c. 3
d. 4

25. **DIVA:OPERA :: ____ : ____**

a. producer:theatre b. director:drama c. conductor:bus d. thespian:play

26. **7, 10, 8, 11, 9, 12, ... What number should come next?**

Options a.10 b. 8 c. 14 d. 15 e. 13

27. **36, 34, 30, 28, 24, ... What number should come next?**

Options a.18 b. 28 c. 26 d. 30 e. 22

28. **53, 53, 40, 40, 27, 27, ... What number should come next?**

Options a.18 b. 14 c. 17 d. 8 e. 7

29. **Tanya is older than Eric.**
Cliff is older than Tanya.
Eric is older than Cliff.
If the first two statements are true, the third statement is ___
a. true
b. false
c. uncertain

DSSDPD By CoHP Vyas

30.

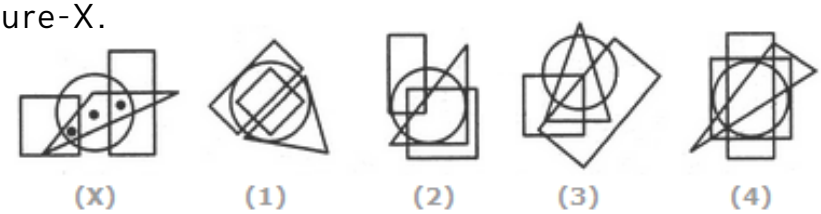

Select the figure which satisfies the same conditions of placement of the dots as in Figure-X.

Options a. 1
b. 2
c. 3
d. 4

31. **Army : Logistics :: ? : ?**

a. Team:Indivitual b.Fight:Friends c. Soldier:Men d.Business:Strategy

Option d. Business : Strategy

Second is required for the first to be successful.

32.

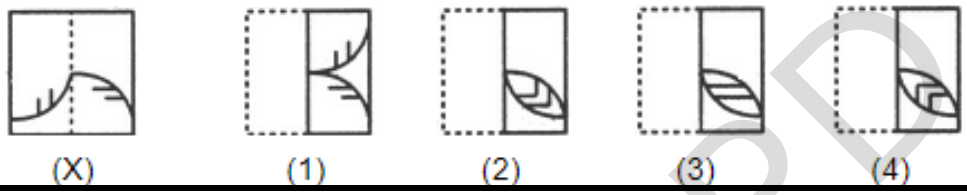

Find out from amongst the four alternatives as to how the pattern would appear when the transparent sheet is folded at the dotted line.

Options a. 1
b. 2
c. 3
d. 4

33. **Three of the four are alike in a certain way & so form a group. Which does not belong to that group**

(a) Robust : Weak (b) Chaos : Peace (c) Cruel : Kind (d) Abduct : Kidnap

34. **If birth : death :: living : _____**

Options a. death b. dying c. fighting d. crying e. killing

35.

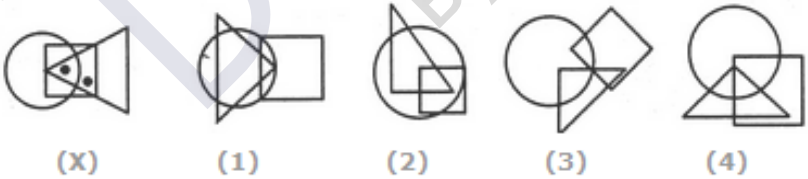

Select the figure which satisfies the same conditions of placement of the dots as in Figure-X.

Options a. 1
b. 2
c. 3
d. 4

36. **In the following question select the one which is different from the other three responses.**

Options a. DEB b. RTP c. HIF d. NOL

37. **Choose the alternative which is closely resembles the water-image of the given combi**

NUCLEAR

(1) RAELCUN (2) NUCLEAR

(3) NUCLEAR (4) NUCLEAR

DSSDPD By Col PP Vyas

38.	**Find out from amongst the four alternatives as to how the pattern would appear when the transparent sheet is folded at the dotted line.** 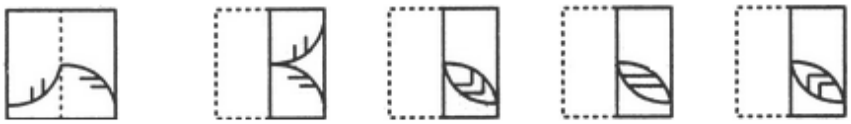 (X) (1) (2) (3) (4) **Options** a. 1 b. 2 c. 3 d. 4
39.	**From the four positions of a dice given below, find the color which is opposite to yellow ?** 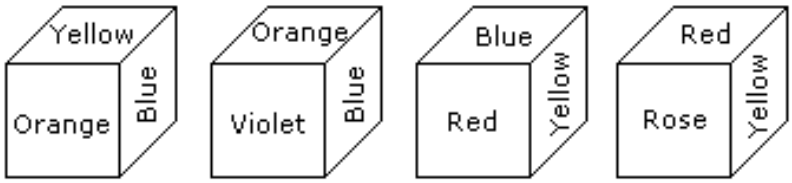 **Options** a. Blue b. Violet c. Red d. Rose
40.	**1 : 2 :: (a) : 6** **Options** a. 1 b. 2 c. 3 d. 4 e. 12

DOSDPD By Col PP Vyas

Test Details

- **Test name: OIR - 1**
- Time Limit: 30 min
- Total Question: 40q
- Level: Easy to Difficult (Similar to SSB OIR)

Check your solutions

https://oir-list.colonelvyas.org